Square and Cube Numbers - Questions

Key Stage 2: 2003 Paper A

1.

16 Here are four digit cards.

7	5	2	1

Choose two cards each time to make the following two-digit numbers.

The first one is done for you.

an even number	5 2
a multiple of 9	
a square number	
a factor of 96	

16i

16ii

2 marks

Key Stage 2: 2004 Paper A

1.

12 Here is a sorting diagram for numbers.

Write a number **less than 100** in each space.

	even	**not** even
a square number		
not a square number		

12i

12ii

2 marks

Key Stage 2: 2005 Paper A

1.

19 Find two **square numbers** that total 45

☐ + ☐ = 45

19

1 mark

Key Stage 2: 2009 Paper B

1.

19

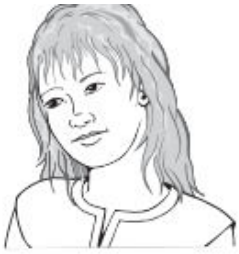

Lara chooses a **square number**.

She rounds it to the nearest hundred.

Her answer is 200

Write **all** the possible square numbers Lara could have chosen.

_____ 19i

19ii

2 marks

Key Stage 2: 2012 Paper B L6

1.

6 Which square number is **closest** to 1000?

☐ *(1 mark)*

Key Stage 2: 2013 Paper B

1.

23 36 and 64 are both square numbers.

They have a sum of 100

Find two **square** numbers that have a sum of **130**

☐ **and** ☐ 23

1 mark

Key Stage 2: 2016 Paper 1 Arithmetic - Sample

1.

13 $4^2 =$

1 mark

Key Stage 2: 2016 Paper 1 Arithmetic

1.

19 $3^2 + 10 =$

1 mark

Key Stage 2: 2018 Paper 1 Arithmetic

1.

8	$6^2 + 10 =$	1 mark

Key Stage 2: 2019 Paper 1 Arithmetic

1.

16	$3^3 =$	1 mark